Name: _____ Date: _____

I Use Reasoning

ARITHMETIC

Julia is making 2 necklaces. She has some △ and some ▲.

Follow these instructions to draw the 2 necklaces.

Necklace 1 must

- contain 4 △ and 4 ▲
- follow a pattern.

Necklace 2 must

- contain fewer △ than ▲
- follow a pattern.

1

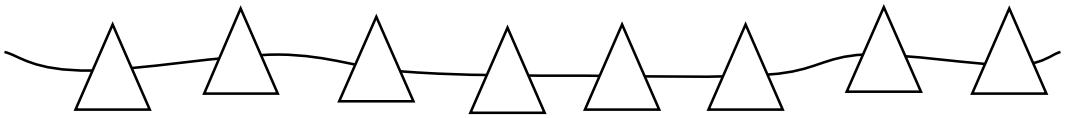

2

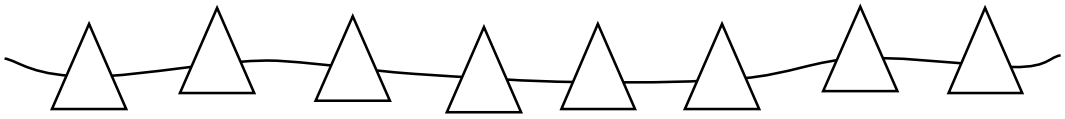

© ERPI Reproduction and/or modifications authorized
only in classes where the *Digit* series is used.